YOUR TASKS

1.

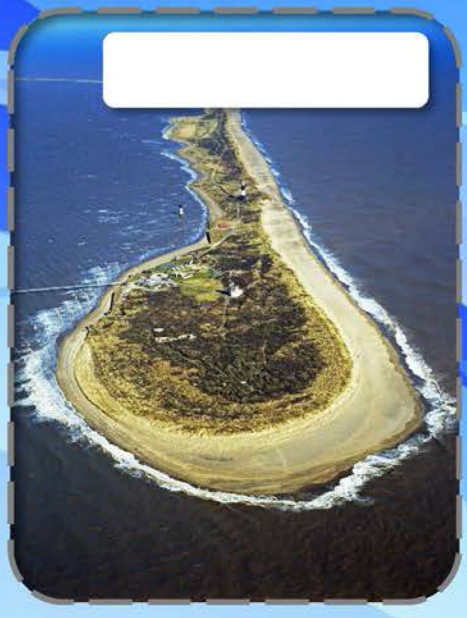

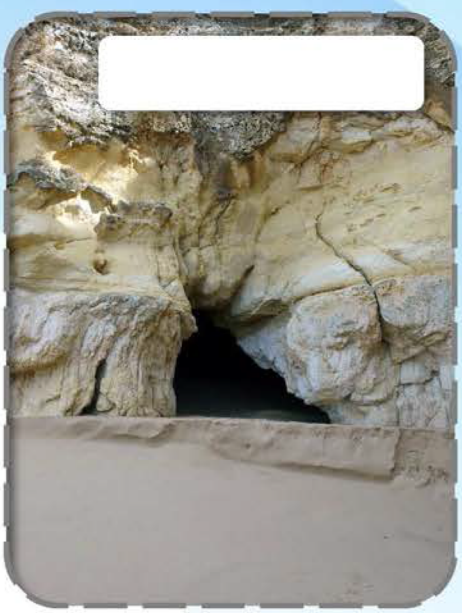

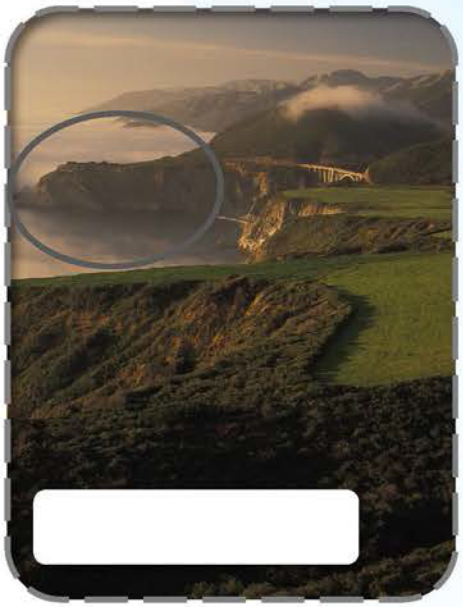

LOOK AT THESE COASTAL FEATURES. USING THE WORD BOX BELOW, LABEL ALL THE IMAGES.
2. THEN CUT THEM ALL OUT.
3. SORT YOUR COASTAL FEATURES INTO TWO GROUPS: THOSE THAT ARE FORMED BY EROSION AND THOSE THAT ARE FORMED BY DEPOSITION.

MISSING WORDS:

LAGOON, STUMP, STACK, CLIFF, SAND DUNES, BEACH, CAVE, BAY, HEADLAND, ARCH, SPIT

3D Geography
© www.3dgeography.co.uk

COASTS GEOGRAPHY

COASTAL FEATURES

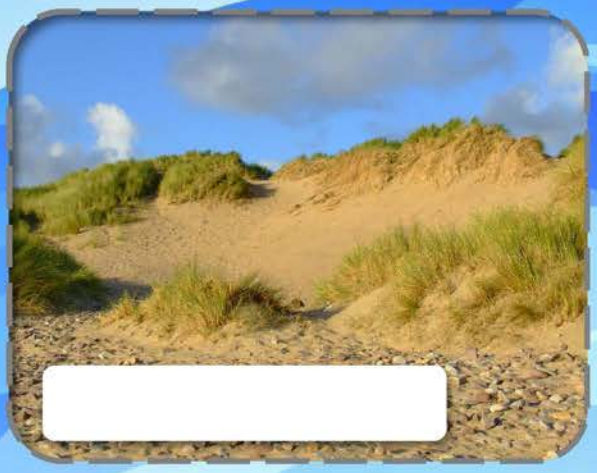

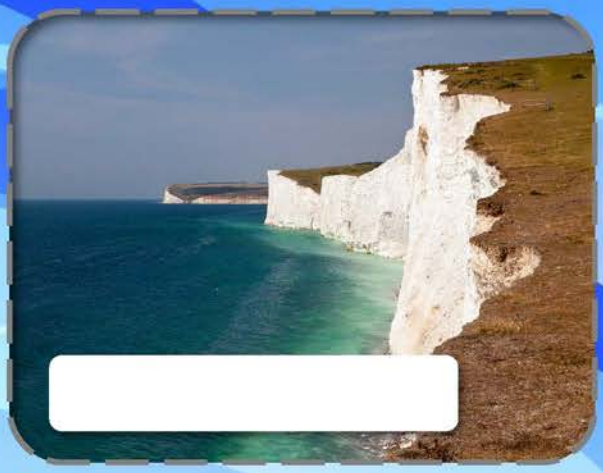

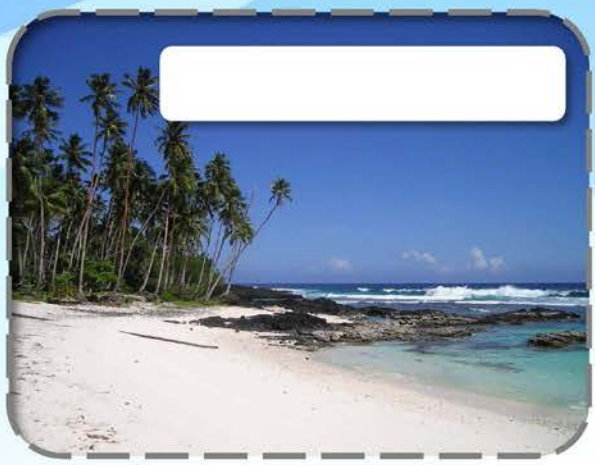

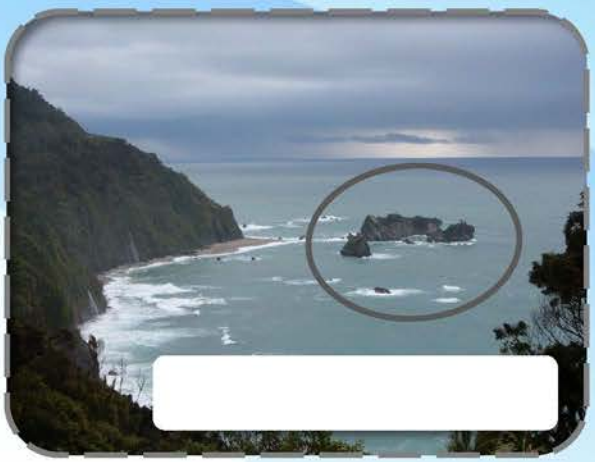

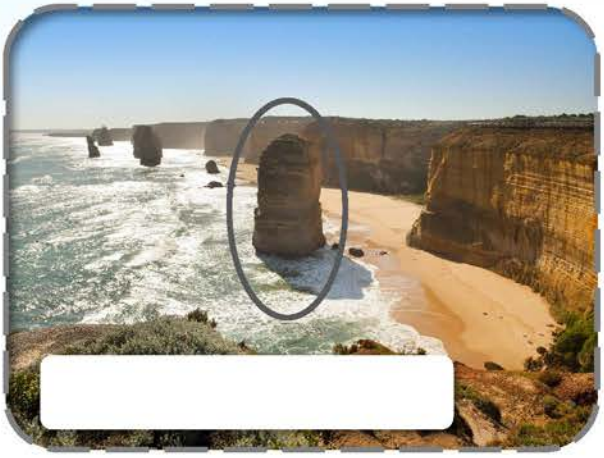

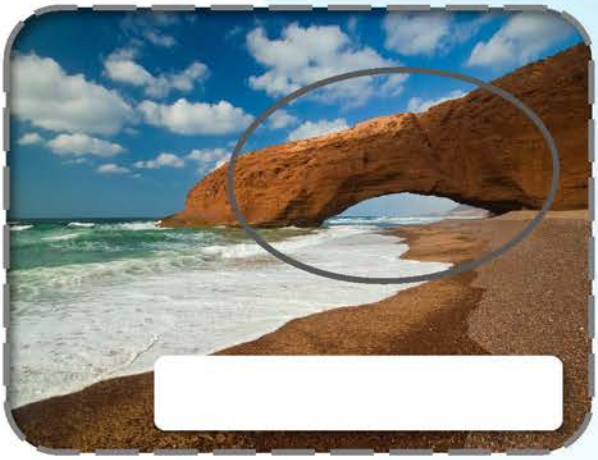

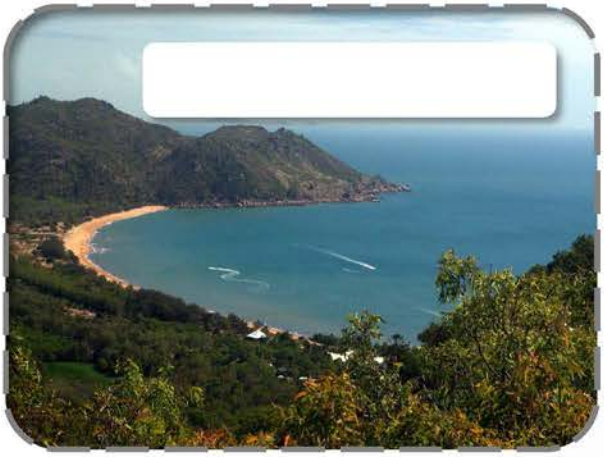

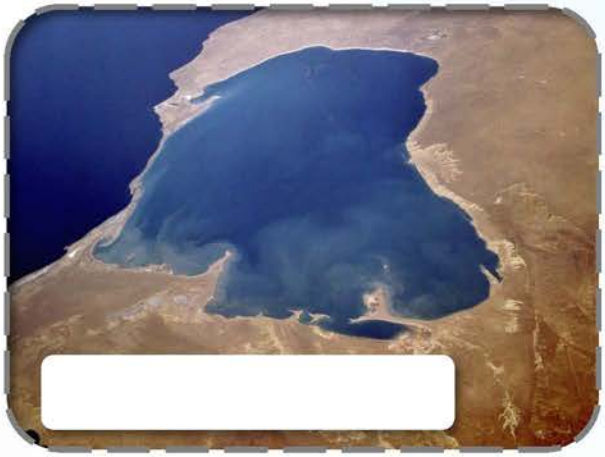

3D Geography

© www.3dgeography.co.uk

COASTAL LANDFORMS - FORMED BY DEPOSITION

3D Geography
© www.3dgeography.co.uk

COASTAL LANDFORMS - FORMED BY EROSION

3D Geography
© www.3dgeography.co.uk

COASTAL LANDFORMS - FORMED BY DEPOSITION

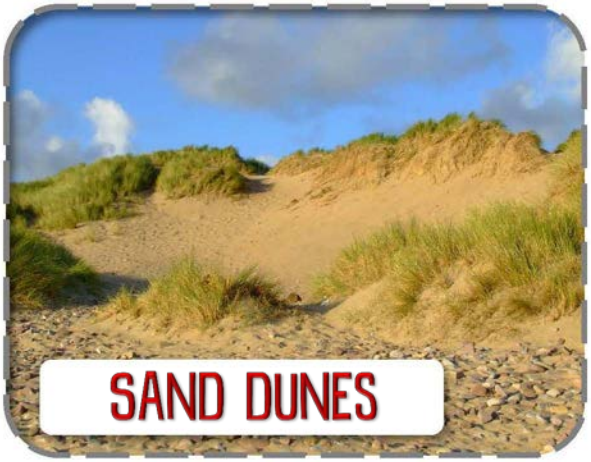

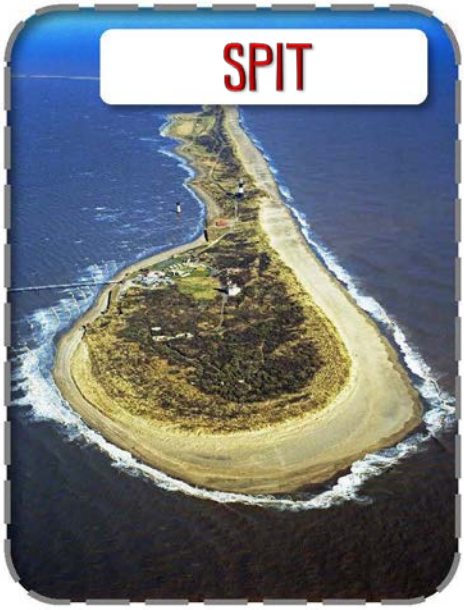

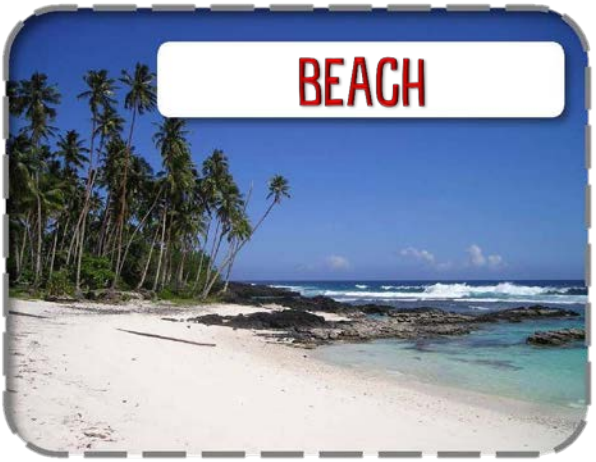

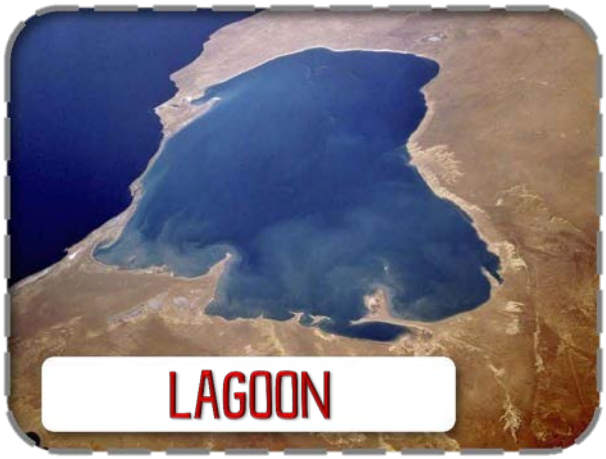

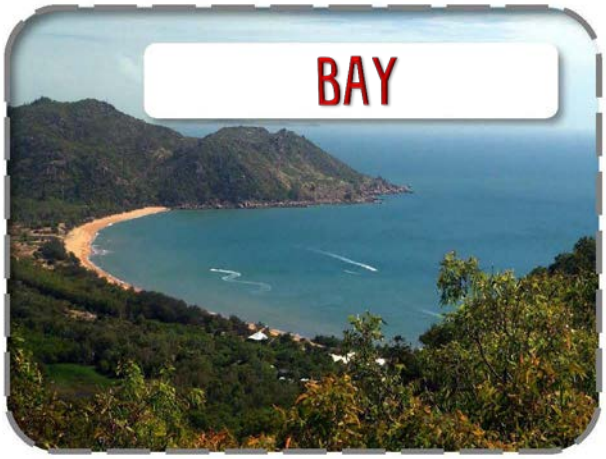

Answers

3D Geography
© www.3dgeography.co.uk

COASTAL LANDFORMS - FORMED BY EROSION

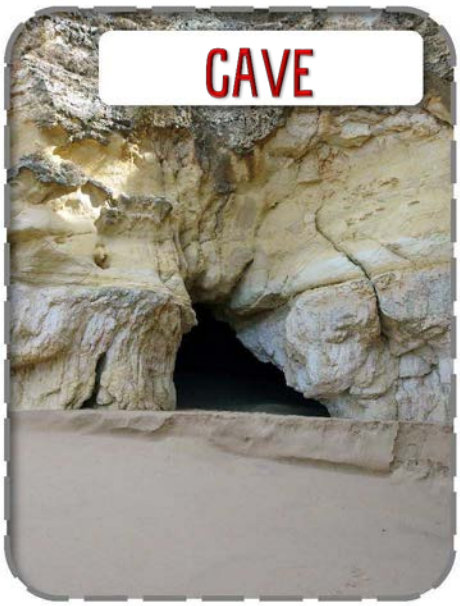

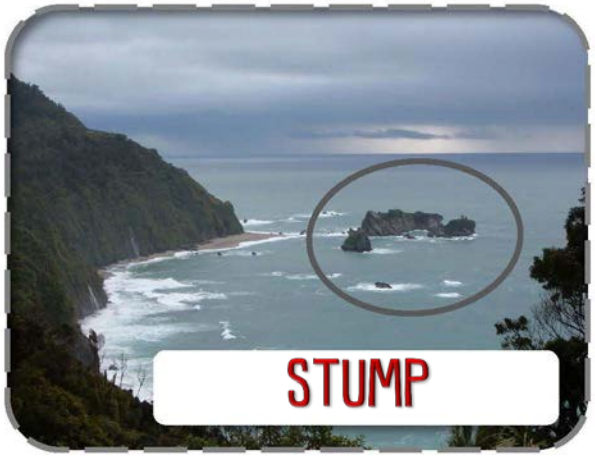

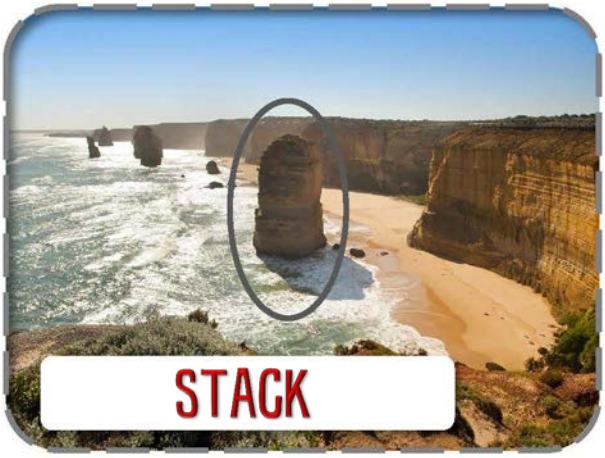

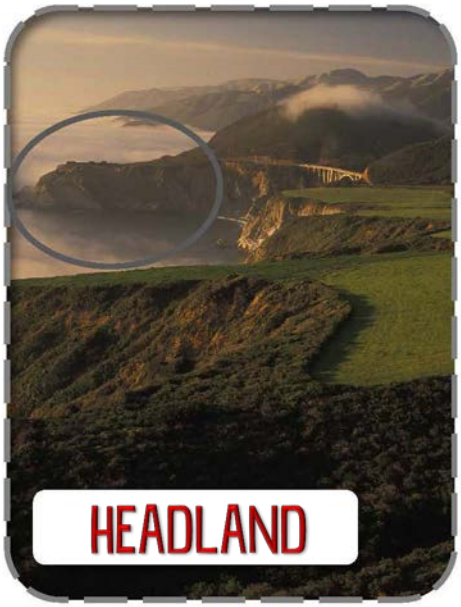

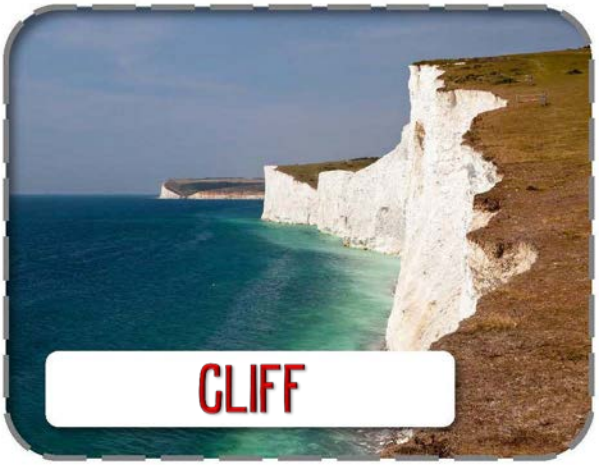

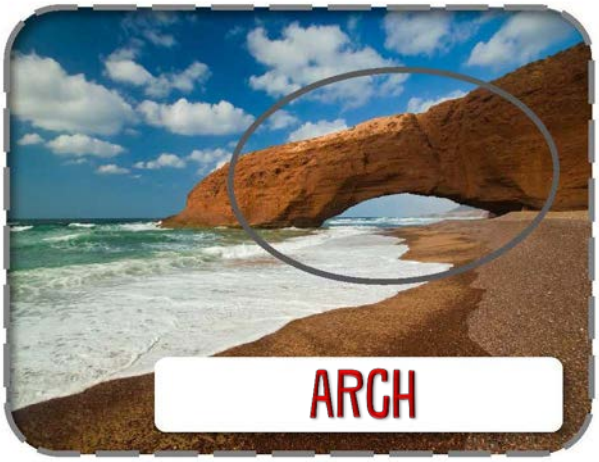

Answers

3D Geography

© www.3dgeography.co.uk